**Name**

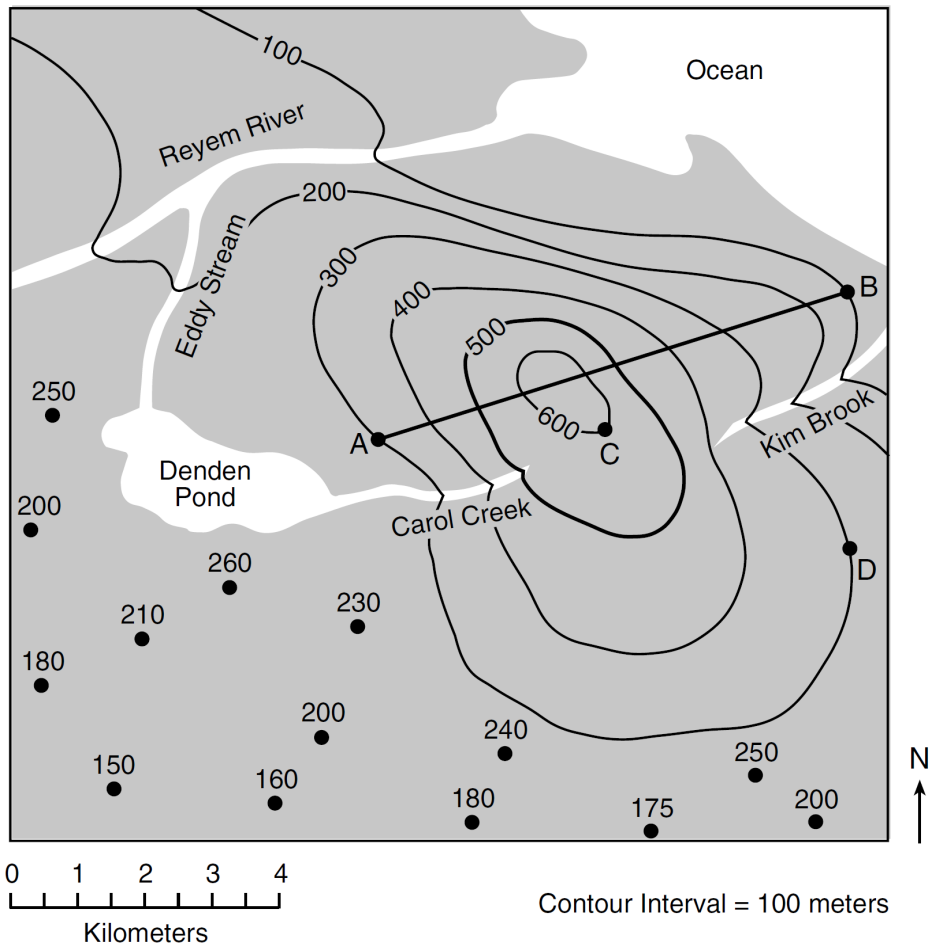

Base your answers to questions **1** through **3** on the topographic map in your answer booklet and on your knowledge of Earth science. Points *A, B*, *C*, and *D* represent locations on Earth's surface. Elevations are measured in meters.

1. Identify the compass direction toward which Kim Brook flows. Describe the evidence shown on the map that indicates the water flows downhill in that compass direction.

2. Calculate the gradient between points *C* and *D*. Label your answer with the correct units.

3.

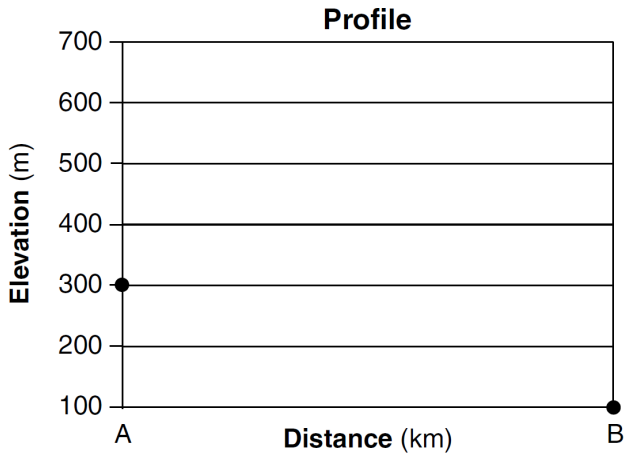

On the grid construct a topographic profile along line *AB* by plotting the elevation of each contour line that crosses *AB*. The elevations of points *A* and *B* have been plotted on the grid. Connect all ten plots with a line from *A* to *B* complete the profile.

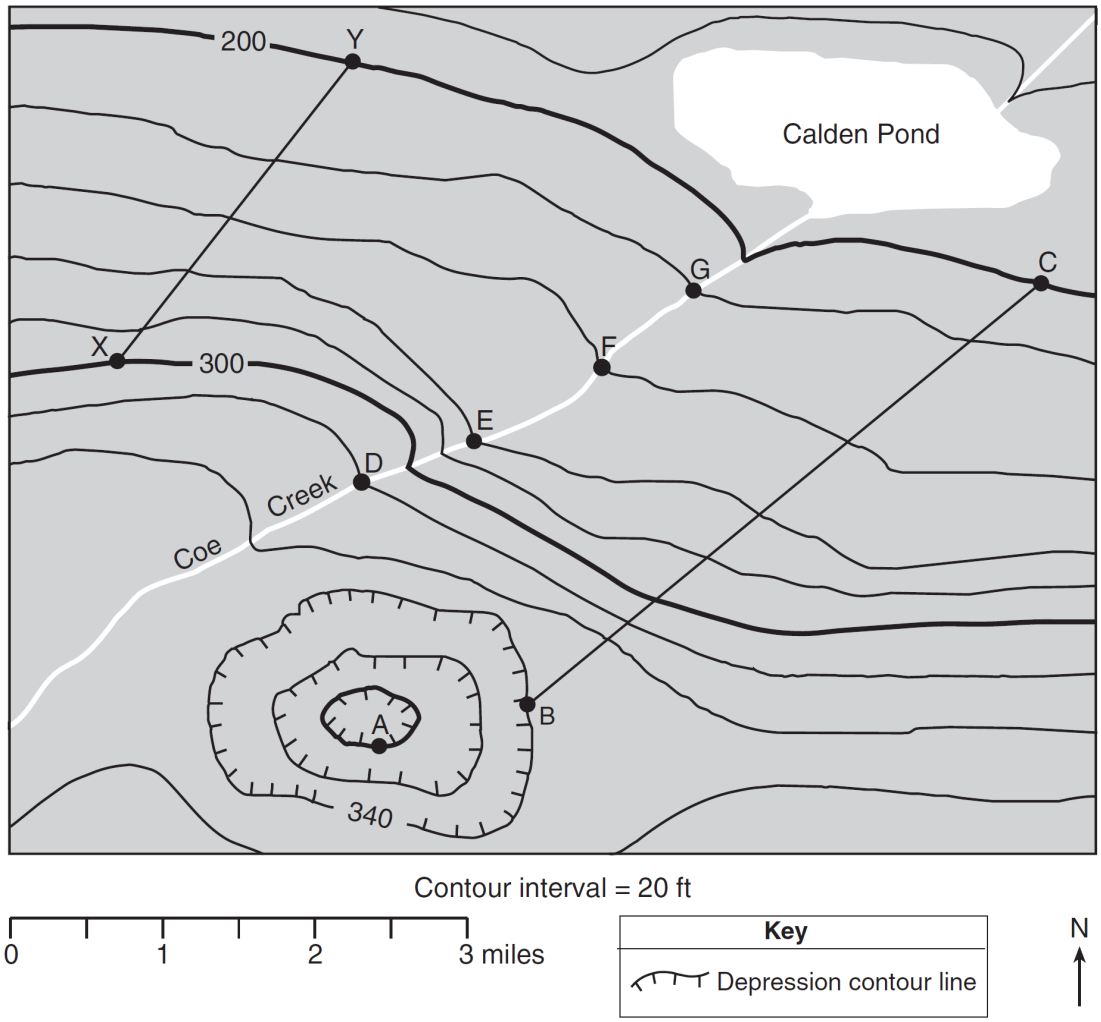

Base your answers to questions **4** through **8** on the topographic map below and on your knowledge of Earth science. Point *A* represents a location on Earth's surface. Lines *BC* and *XY* are reference lines on the map. Points *D, E, F,* and *G* represent locations along Coe Creek. Elevations are shown in feet.

4. Calculate the gradient along line *XY*. Label your answer with the correct units.

5. Describe how the contour lines indicate that Coe Creek flows faster between locations *D* and *E* than between locations *F* and *G*.

6. Describe the evidence shown on the map that indicates Coe Creek flows toward the northeast.

7.

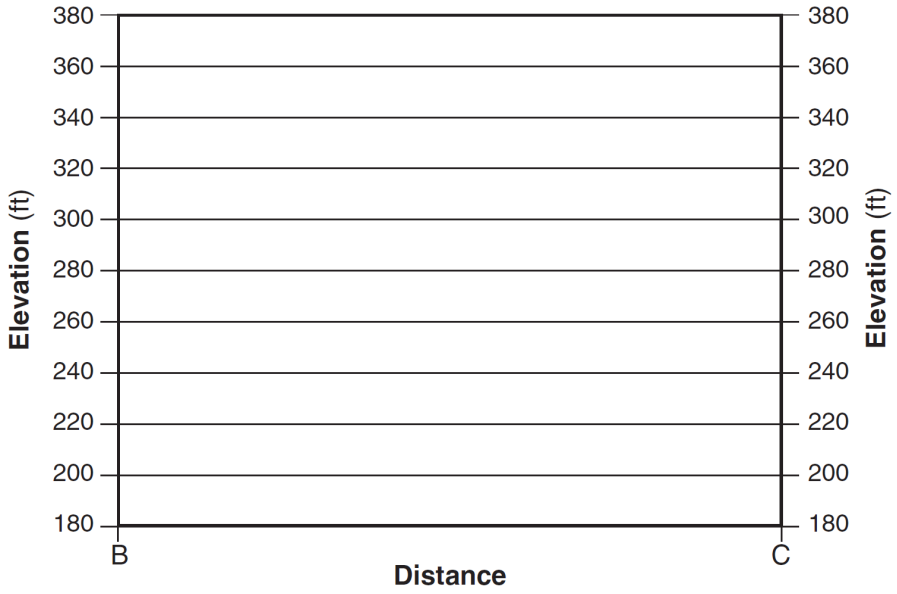

On the grid below, construct a topographic profile of the land surface along the line from point *B* to point *C*. Plot the elevation of *each* contour line that crosses line *BC*. Connect *all nine* plots with a line to complete the profile.

8. What is the elevation of location *A*?

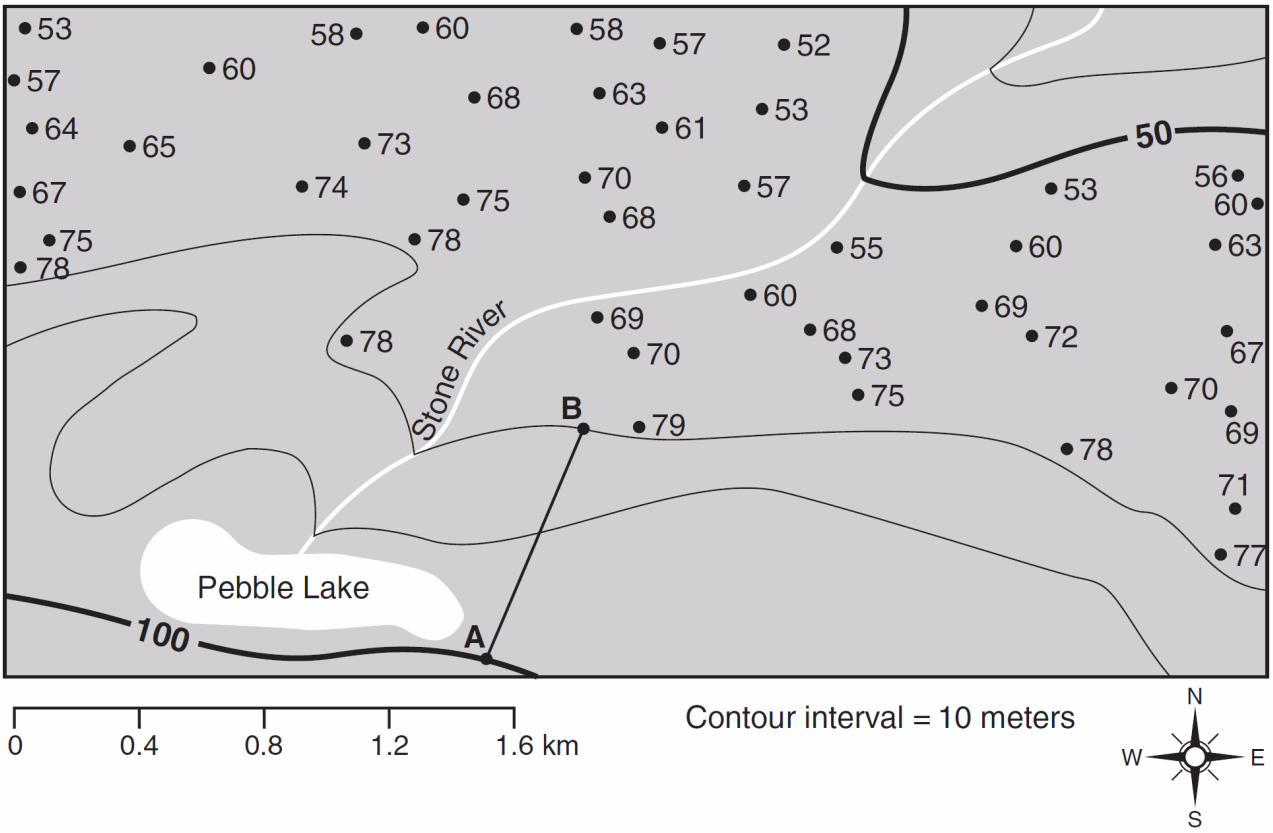

Base your answers to questions **9** through **11** on the topographic map below and on your knowledge of Earth science. Some contour lines have been drawn. Line *AB* is a reference line on the map.

9. Calculate the gradient along the reference line from *A* to *B*, in meters per kilometer.

10. State a likely surface elevation of Pebble Lake.

11. On the map, draw the 60-meter and 70-meter contour lines. The contour lines should extend to the edges of the map.

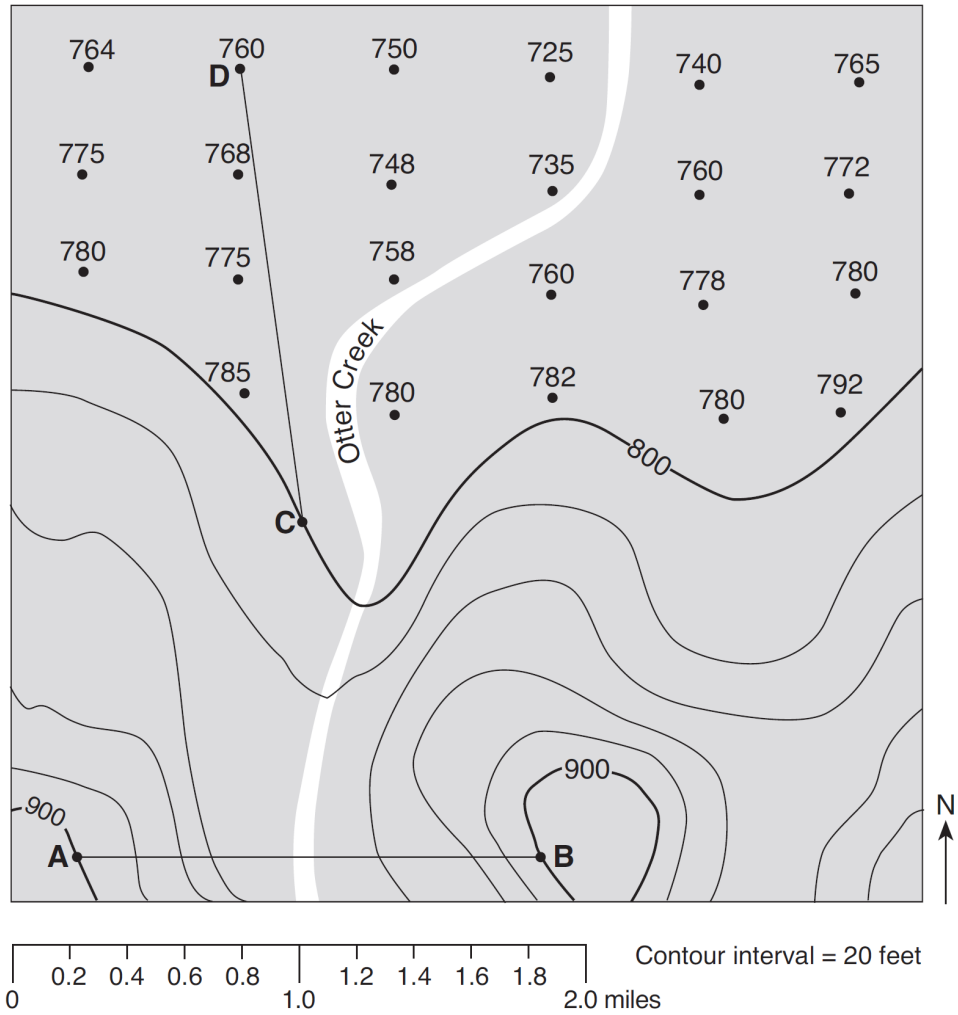

Base your answers to questions **12** through **15** on the map below, which shows elevations in feet at various points. The southern part of the map has contour lines representing elevations at 20-foot intervals. Lines *AB* and *CD* are reference lines on the map.

12. Explain how the contour lines indicate the direction of flow of Otter Creek.

13. Calculate the gradient along line *CD* and label your answer with the correct units.

14.

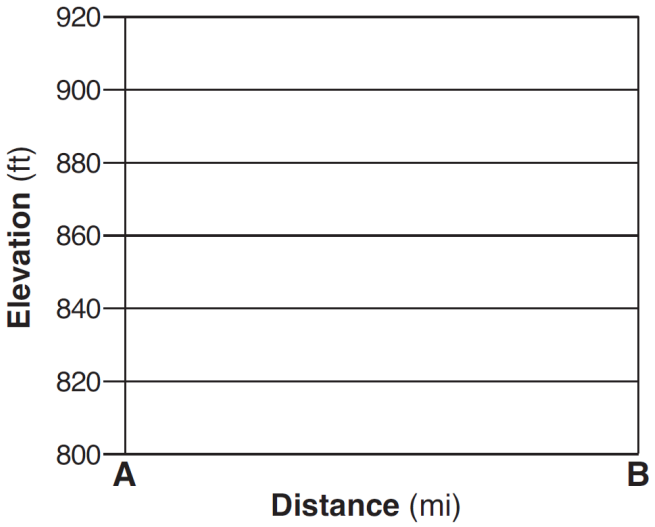

On the grid below, construct a topographic profile along line *AB* by plotting the elevation of *each* contour line that crosses line *AB*. Connect the plots with a line to complete the profile.

15. On the map, draw contour lines for the 780-ft, 760-ft, and 740-ft elevations. Extend your contour lines to the edges of the map.

16.

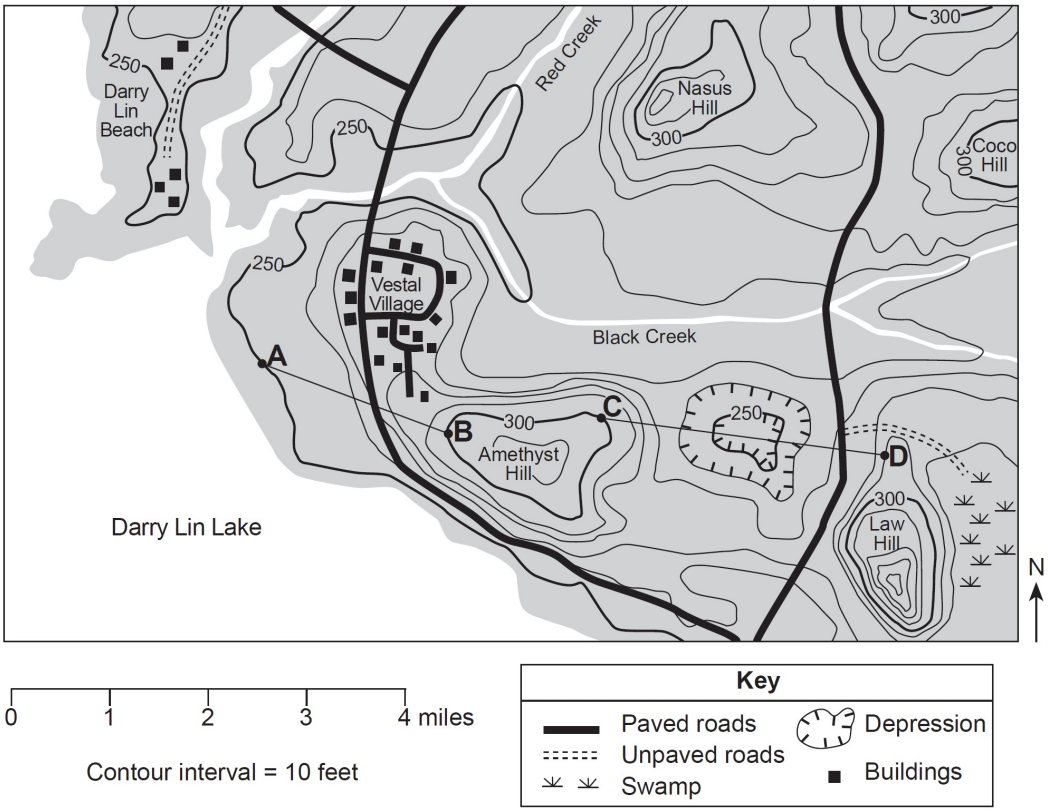

Base your answer to the following question on the topographic map below and on your knowledge of Earth Science. Points *A*, *B*, *C*, and *D* represent locations on the surface of Earth. Elevations are measured in feet.

Which cross section represents an accurate profile of the landscape between points *C* and *D*?

A)

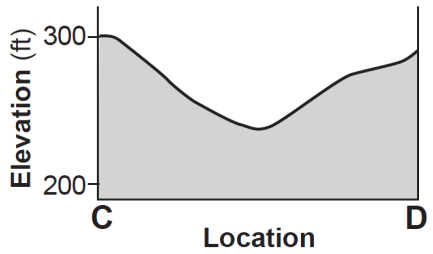


B)

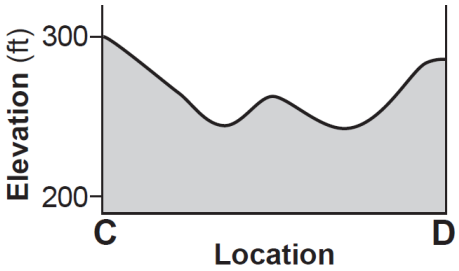


C)

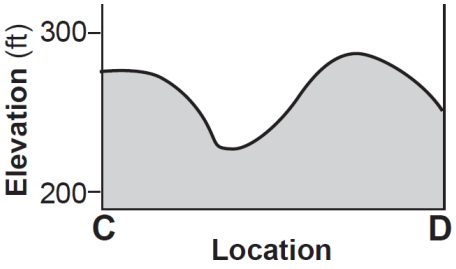


D)

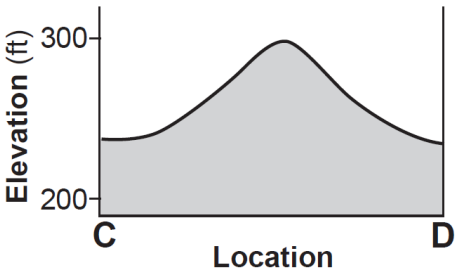

17.

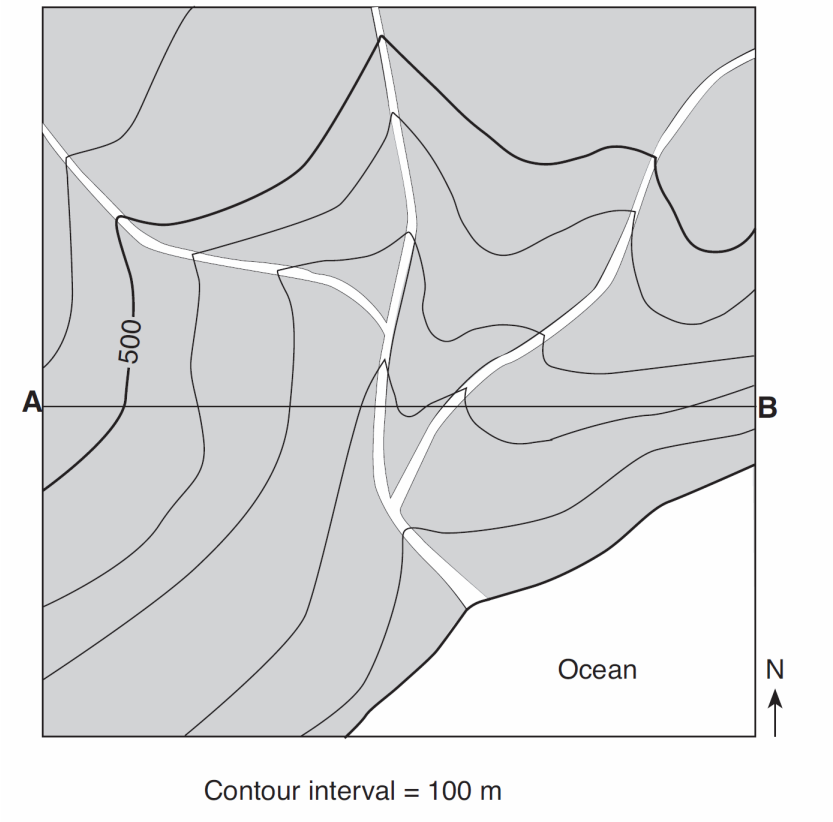

The contour map below shows elevations recorded in meters. Line *AB* is a reference line on the map.

Which graph best represents the profile from point *A* to point *B*?

A)

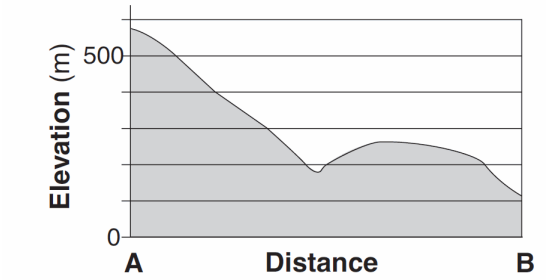


B)

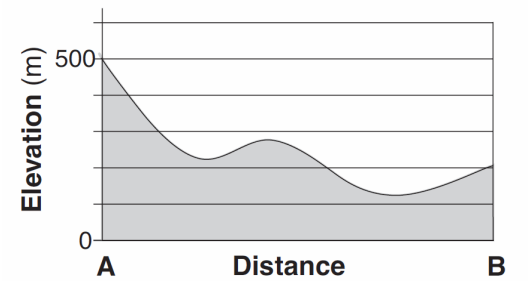


C)

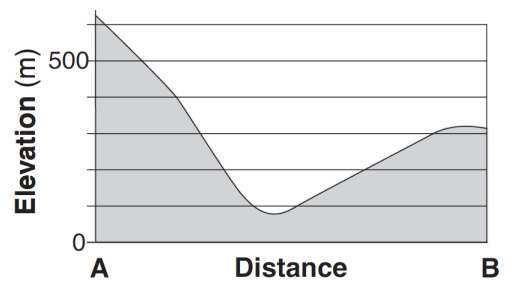


D)

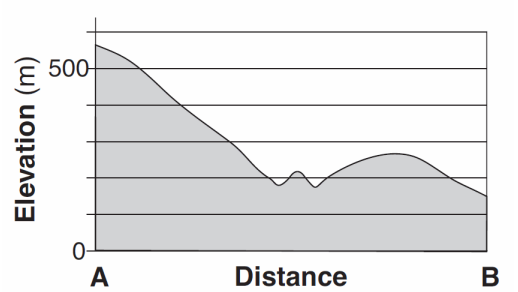


18.

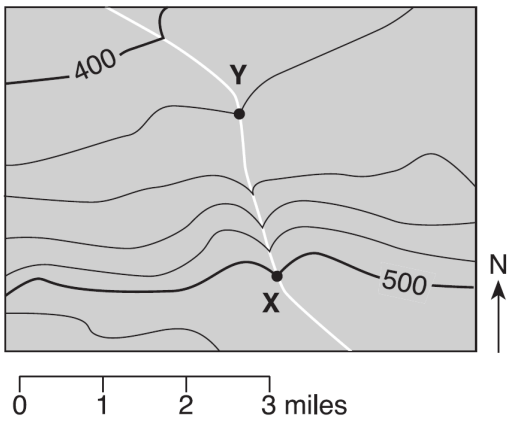

The topographic map below shows a stream crossing several contour lines and passing through points *X* and *Y*. Elevations are measured in feet.

What is the approximate gradient between point *X* and point *Y*?

A) 10 ft/mi B) 20 ft/mi C) 40 ft/mi D) 80 ft/mi

19.

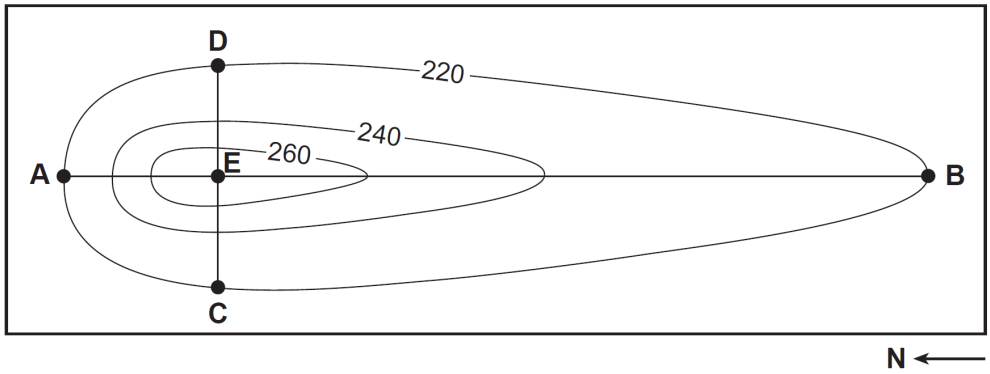

Base your answer to the following question on the contour map below, which shows a hill formed by glacial deposition near Rochester, New York. Letters *A* through *E* are reference points. Elevations are in feet.

**Contour Map**

Which description best compares the gradients of this hill?

A) *AE* and *EB* have the same gradient.
B) *AE* has a steeper gradient than *EB*.
C) *CE* has a steeper gradient than *ED*.
D) *CE* and *AE* have the same gradient.

20.

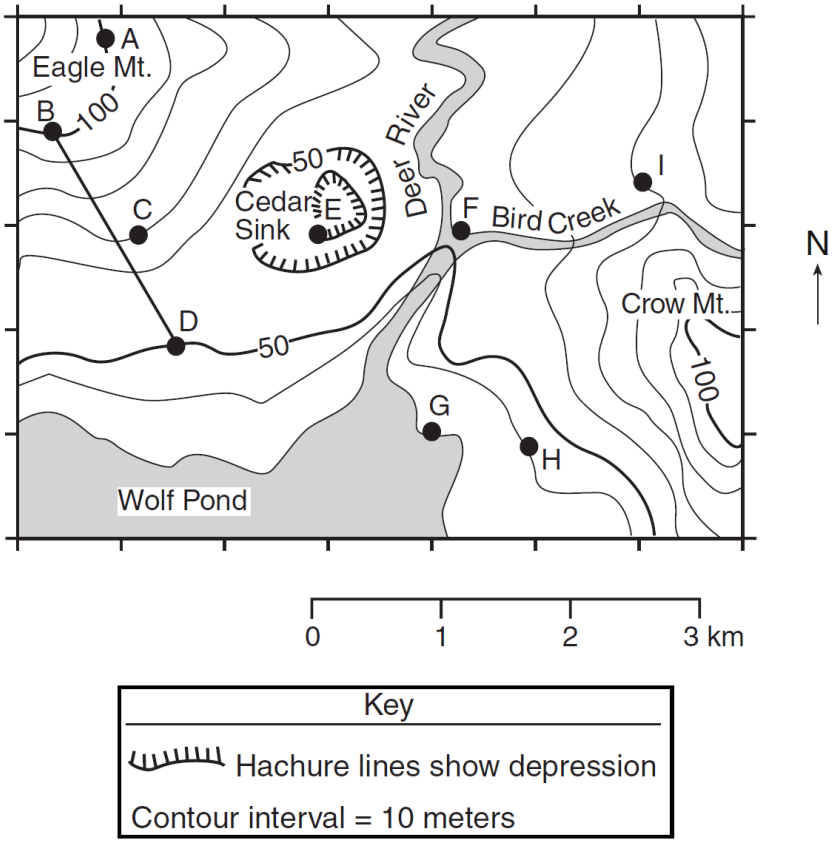

Base your answer to the following question on the topographic map below. Points *A* through *I* are locations on the map. Elevations are shown in meters.

Which locations have the same elevation?

A) *A* and *C*  B) *B* and *E*  C) *C* and *I*  D) *F* and *G*